Banknote Reproduction Conditions

All conditions relate to:

- The reproduction of all or part of a banknote;
- Whether the front or the back of a banknote is reproduced;
- For reproductions of all banknotes issued by the Bank of England whether current legal tender or not;
- For all possible reproductions, including modified or distorted reproductions.

Reproduction Conditions		Physical Reproductions	Digital/Other Reproductions
1.	Reproductions must be one sided only.	**Required**	**Not Required**
2.	Reproductions must not be the same size as actual banknotes; they must be at least 25% smaller or at least 25% larger.	**Required**	**Not Required**
3.	Reproductions may not appear in an offensive or inappropriate context or in such a manner that the Bank, in its sole opinion, believes would undermine the integrity of the currency.	**Required**	**Required**
4.	There should be no distortion to the Queen's image (apart from an enlargement, reduction or slant).	**Required**	**Required**
5.(a)	Reproductions must be printed on a material clearly different and distinguishable from materials used to print current series Bank of England banknotes.	**At least one of conditions 5 (a)–(c) must also be met**	**Not Required**
5.(b)	**Reproductions showing more than 50%** of the total surface area of one side must be overprinted with the word "SPECIMEN" unless on a slant of over 20°. SPECIMEN markings must be in bold grey font, at a 45° slant through the centre of the banknote, not less than 1/3 the length and 1/10 the height of the note.		**At least one of conditions 5 (b)–(c) must also be met**
5.(c)	**Reproductions showing less than 50%** of the total surface area of one side do not need to be slanted or overprinted with the word "SPECIMEN".		

Making £5

Amazing Fact

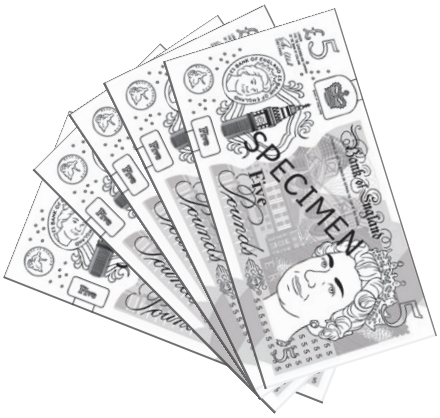

The first five-pound notes were handwritten and go back as far as 1793!

Challenge

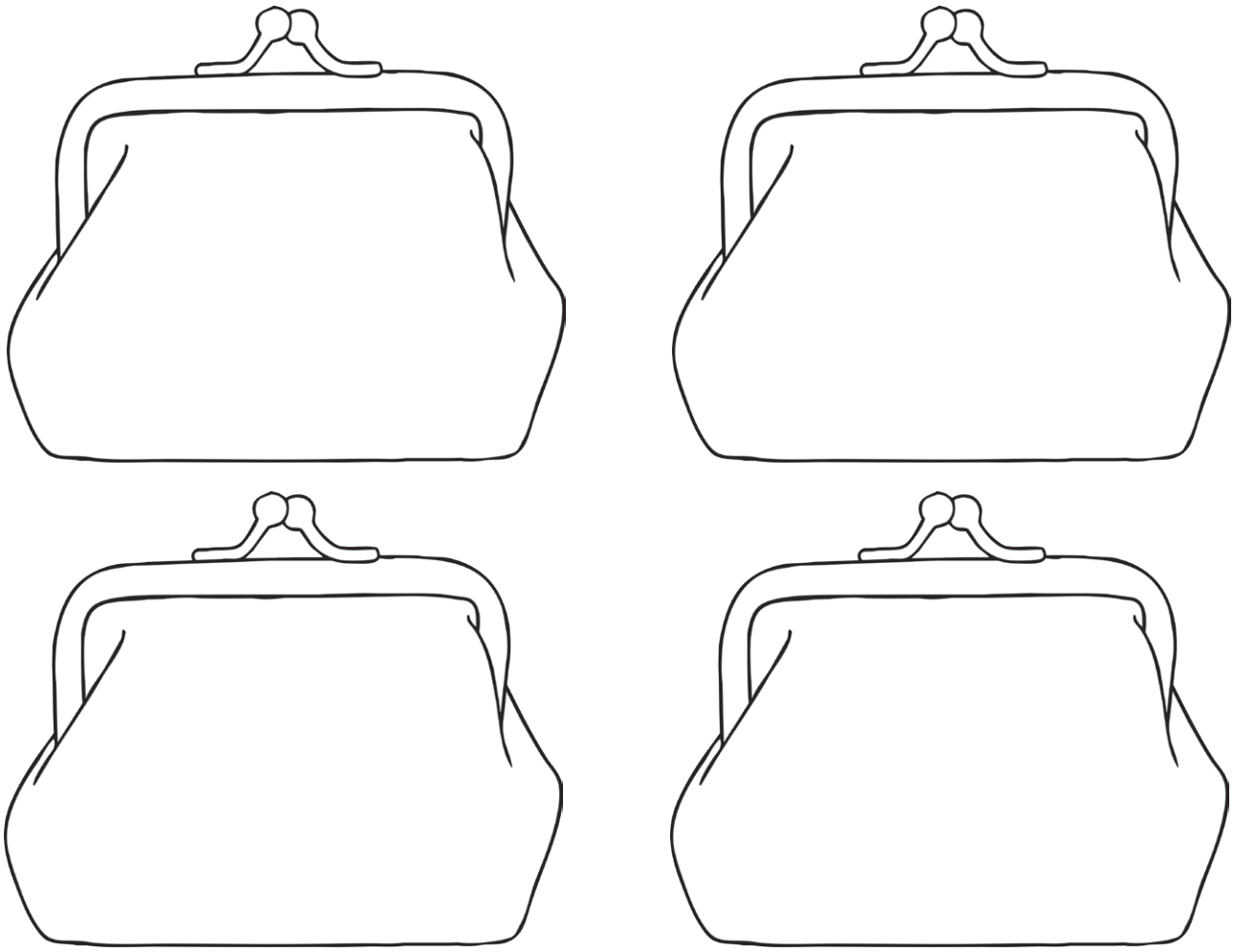

Can you make £5 using different coins, in four different ways? Draw your coins in the purses below.

You could also try to find out:

- how tall a pile of £5 notes totalling £1,000,000 would be;
- how long the line of £1,000,000 notes would be if they were placed end to end;
- about the designs on modern banknotes.