➜ Textbook 3B p196

Fractions of a set of objects 2

1

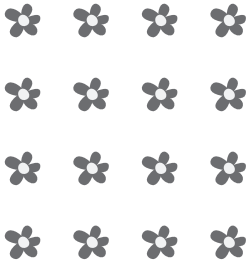

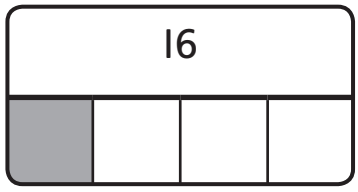

a) Find $\frac{1}{4}$ of 16 flowers.

16 ÷ 4 = ☐

$\frac{1}{4}$ of 16 flowers = ☐ flowers

b)

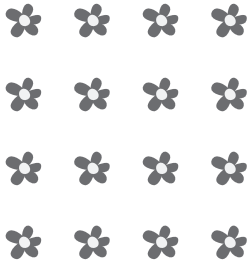

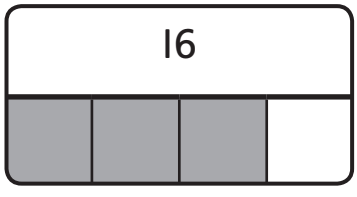

Find $\frac{3}{4}$ of 16 flowers.

16 ÷ 4 = ☐

☐ × 3 = ☐

$\frac{3}{4}$ of 16 flowers = ☐ flowers

c)

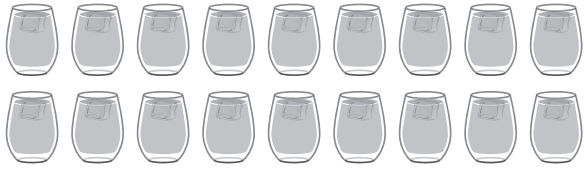

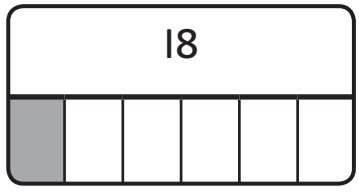

Find $\frac{1}{6}$ of 18 glasses.

☐ ÷ ☐ = ☐

$\frac{1}{6}$ of 18 glasses = ☐ glasses

d)

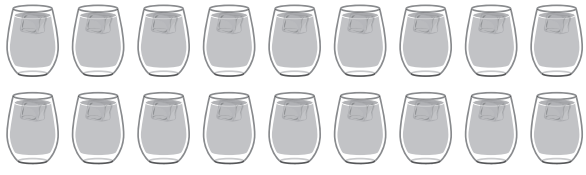

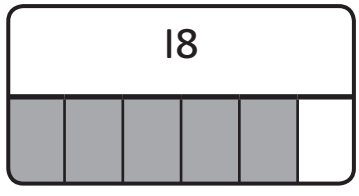

Find $\frac{5}{6}$ of 18 glasses.

☐ ÷ ☐ = ☐

☐ × ☐ = ☐

$\frac{5}{6}$ of 18 glasses = ☐ glasses

© Pearson Education Ltd 2018