Ordering numbers

1

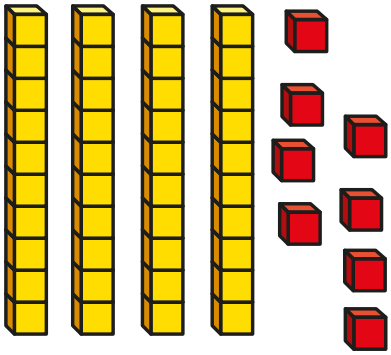

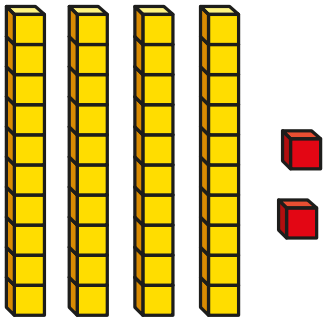

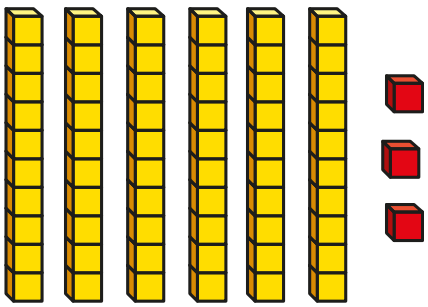

a) What numbers are shown?

b) Write the numbers in order.
Start with the smallest.

smallest

greatest

2 Three hens lay these eggs.

Hen 1	Hen 2	Hen 3
10 eggs 10 eggs 10 eggs	10 eggs 5 eggs 4 eggs	10 eggs 10 eggs 10 eggs 10 eggs 10 eggs 3 eggs

Put the number of eggs in order.
Start with the greatest number.

greatest		smallest

3

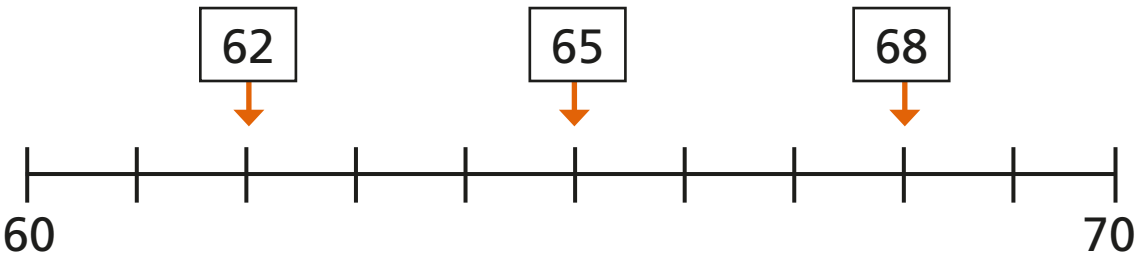

Three numbers are labelled on a number line.

Write the numbers in order.
Start with the smallest number.

smallest ☐ ☐ ☐ greatest

4 Put the numbers in order.
Start with the smallest number.

a) 53, 58, 47 ☐, ☐, ☐

b) 19, 83, 7 ☐, ☐, ☐

5 Tick all the numbers between 80 and 100

72 **95** **11** **85** **9**

© White Rose Maths 2020